Colegio San Carlos de Quilicura
Matemática/ Primero básico
YBJ /2021

Matemática nº3
Primeros básicos Básicos
Repaso números hasta 10

Nombre	Curso	Fecha
	1º ____	_____/____/ 2021

1. Dibuja la cantidad de elementos que indica el número.

6

9

3

2. Dibuja los elementos que faltan en cada grupo.

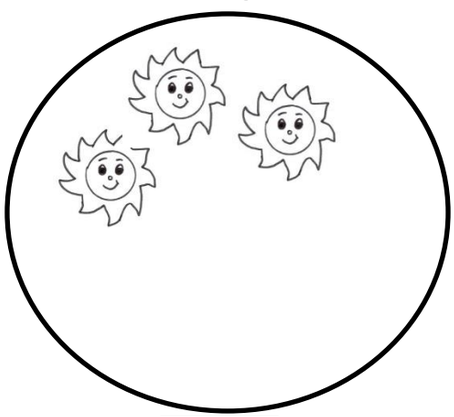

8

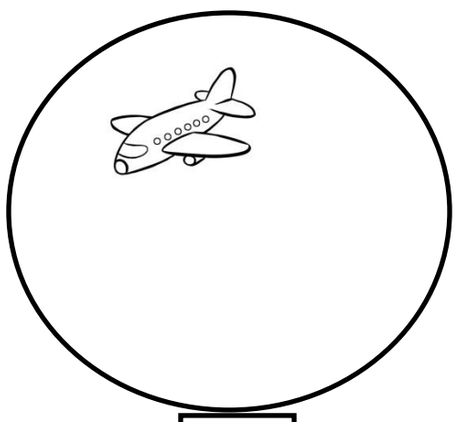

4

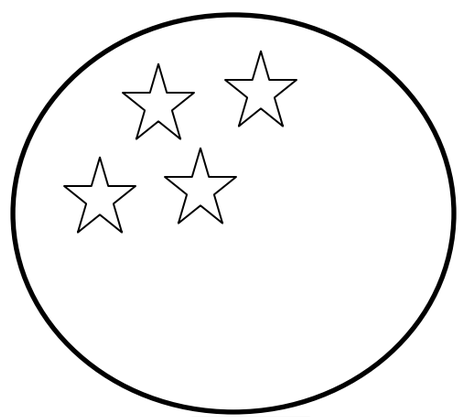

7

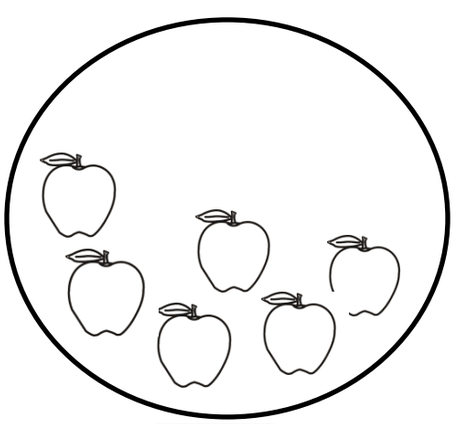

10

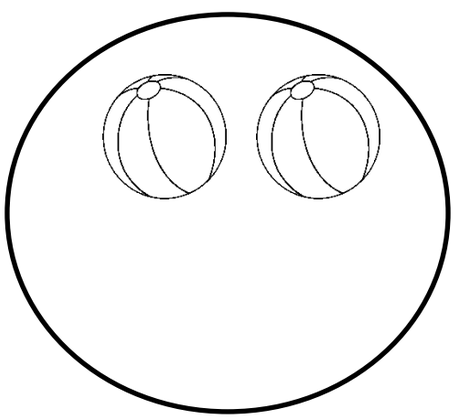

5

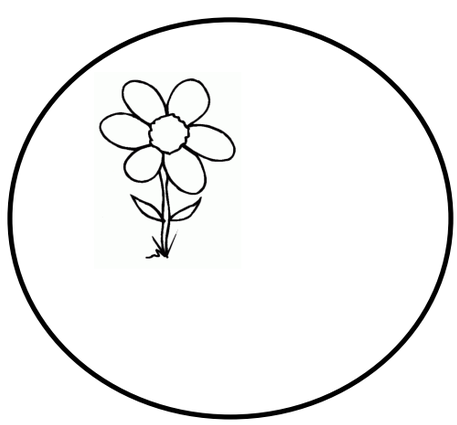

2