Colegio San Carlos de Quilicura
Matemática/ 1º Básico
YBJ /2021

Matemática nº2
Primeros básicos Básicos
Repaso números hasta 10

Nombre	Curso	Fecha
	1º ____	_____/____/ 2021

1.

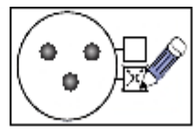

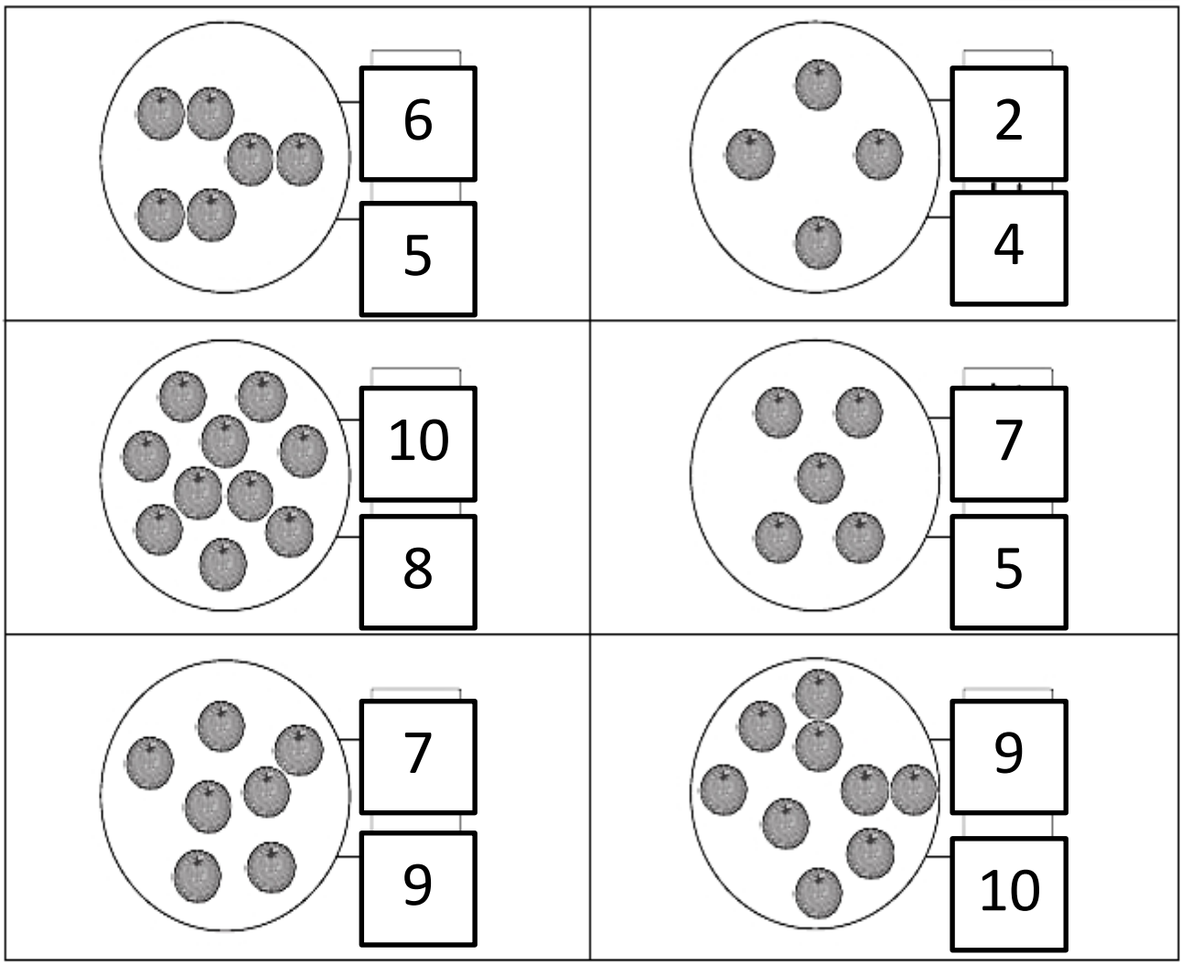

Cuenta y marca con una X el número correspondiente.

2.

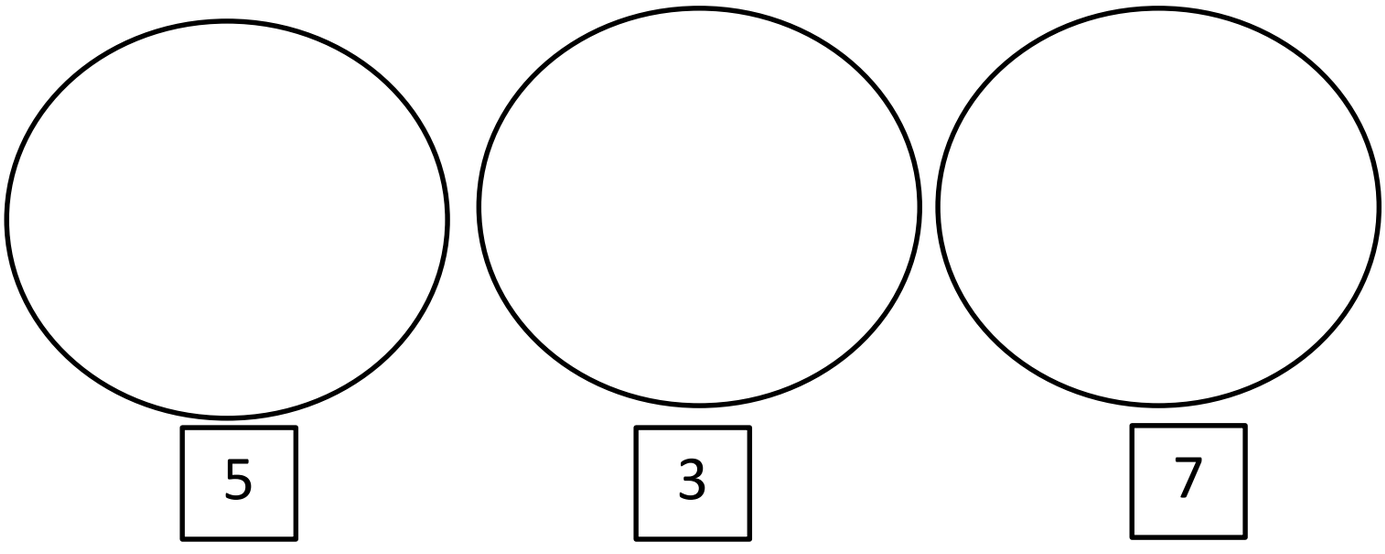

Dibuja la cantidad de elementos que indica el número.